Province of the

EASTERN CAPE

EDUCATION

DIRECTORATE SENIOR CURRICULUM MANAGEMENT (SEN-FET)

HOME SCHOOLING SELF-STUDY WORKSHEET 88

SUBJECT	COMPUTER APPLICATIONS TECHNOLOGY	**GRADE**	12	**DATE**	20/7/20
TOPIC	SOLUTION DEVELOPMENT: Revision	**TERM 1 REVISION**		**TERM 4 CONTENT**	✓
TIME ALLOCATION	30 Minutes				
INSTRUCTIONS	1. This is a Theory Worksheet: 2. You will need a book to write your answers in and something to write with. 3. Answer the following questions in your workbook. **4. WHERE TO FIND THE ANSWERS:** • You may use your CAT textbook to find the answers or alternatively, • you can use the free downloadable CAT textbook provided by the Department of Basic Education. • See the link below to download this book. **THEORY COMPUTER APPLICATIONS TECHNOLOGY:** https://drive.google.com/drive/folders/17mOqPgJ1vHiwcErERV10jnEQgd6xpyj-?usp=sharing With thanks to the Department of Basic Education and the sponsorship of MTN this digital book and exercises are utilized by our CAT Grade 12 learners				

TIPS TO KEEP HEALTHY

1. **WASH YOUR HANDS** thoroughly with soap and water for at least 20 seconds. Alternatively, use hand sanitizer with an alcohol content of at least 60%.
2. **PRACTICE SOCIAL DISTANCING** – keep a distance of 1m away from other people.
3. **PRACTISE GOOD RESPIRATORY HYGIENE**: cough or sneeze into your elbow or tissue and dispose of the tissue immediately after use.
4. **TRY NOT TO TOUCH YOUR FACE.** The virus can be transferred from your hands to your nose, mouth and eyes. It can then enter your body and make you sick.
5. **STAY AT HOME.**

1 Name TWO possible data sources to create mailing labels in a mail merge. (2)

2 The following message appears when one tries to create a Table of Figures for all images in a document: "No table of figures entries found".

What change should you make to the document to ensure a Table of Figures can be generated? (1)

3 Study the screenshot below which shows part of a spreadsheet.

	A	B
1	12	62
2		

Cell B1 contains the formula =A1 * 5.

Give a possible reason why the answer displayed in cell B1 is not 60. (2)

4 Explain the difference between a validation rule and validation text by referring to their functions. (2)

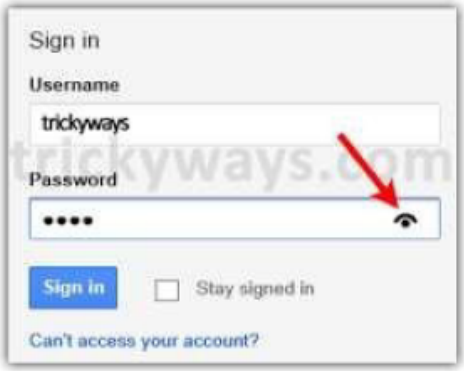

5 What is the function of the 'eye' icon in the screenshot below?

(1)

6 The screenshot below shows part of a spreadsheet listing movie titles.

	A
1	**Movie Title**
2	Gold
3	GoldenEye
4	Goldfinger
5	The Golden Child
6	Ulee's Gold
7	Velvet Goldmine
8	The Golden Compass
9	Ringo and His Golden Pistol
10	Treasure of the Golden Condor
11	The Isle of Sunken Gold

The function =COUNTIF(A2:A11, "Gold*") returns a result of 3.

6.1 Explain the purpose of the '*' in the criterion "Gold*". (2)

6.2 If the criterion were changed to **"Gold"**, what would the result be? (1)

6.3 If the criterion were changed to **"*Gold*"**, what would the result be? (1)

7 The html code

```
<table border="3">
    <tr>
        <td>Cell 1</td>
        <td>Cell 2</td>
    </tr>
    <tr>
        <td>Cell 3</td>
    <tr>
</table>
```

displays the following table in the browser:

Cell 1	Cell 2
Cell 3	

How would you correct the **highlighted** (bold) line (the third line of code) so that the table will display as shown below?

Cell 1	Cell 2
	Cell 3

(2)

8 Mention ONE example of metadata that is saved with a word processing document. (1)

[15]